WORLD eBOOK

World eBooks Activity Sheet

Building Blocks of Mathematics: Fractions

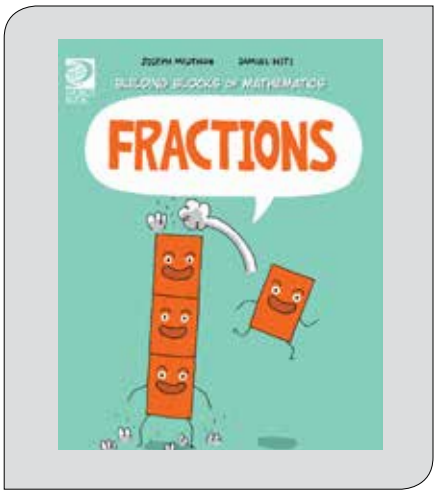

1. Fill in the blank:

   Fractions come from breaking a whole into _____ parts.

2. Fractions are written as 2 numbers separated by a line.
   (a) What is the top number called? _____

   (b) What is the bottom number called? _____

3. What is the fraction of the shaded area of each picture?

(a) 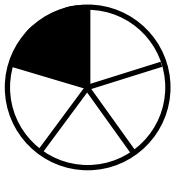 _____

(b) 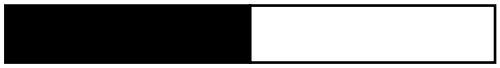 _____

(c) 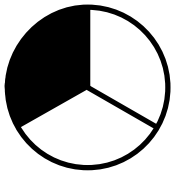 _____

(d) 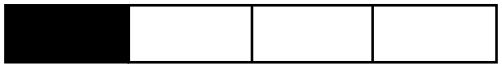 _____

4. Mark the points on the line below to show the fractions.

(a)

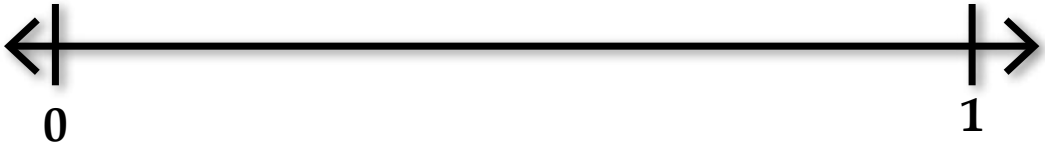

$\frac{1}{4}$

(b)

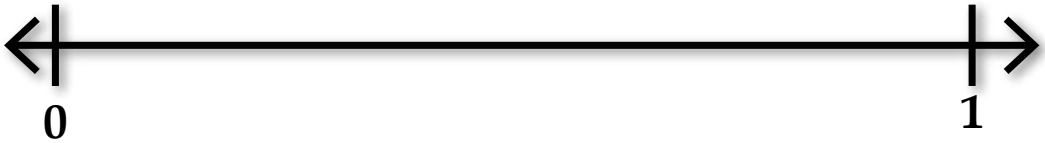

$\frac{1}{8}$

5. Color in the wheels below to show the fractions.

(a) $\frac{3}{10}$ 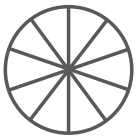

(b) $\frac{9}{10}$ 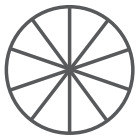

© 2014 World Book, Inc. All rights reserved. WORLD BOOK, WORLD BOOK EBOOKS, and the GLOBE DEVICE are registered trademarks of World Book, Inc. *BB of Mathematics: Fractions*

ANSWERS

1. equal. Fractions come from breaking a whole into equal parts.

2. (a) The number on top is called the numerator.

   (b) The bottom number is called the denominator.

3. (a) 1/5
   (b) 1/2
   (c) 1/3
   (d) 1/4

4.

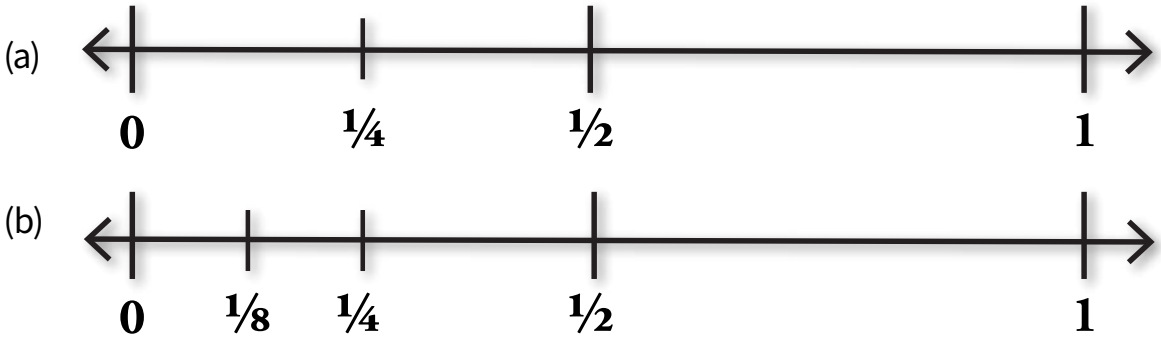

5.

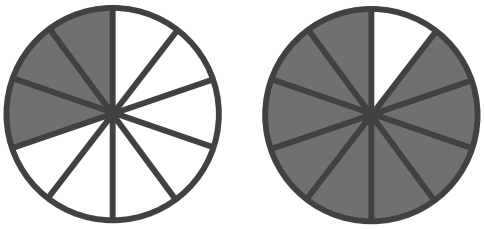

(b) 9/10

3/10 9/10

© 2014 World Book, Inc. All rights reserved. WORLD BOOK, WORLD BOOK EBOOKS, and the GLOBE DEVICE are registered trademarks of World Book, Inc. *BB of Mathematics: Fractions*