WORLD eBOOK

World eBooks Activity Sheet

Trek's Travels: Trek Learns About Numbers

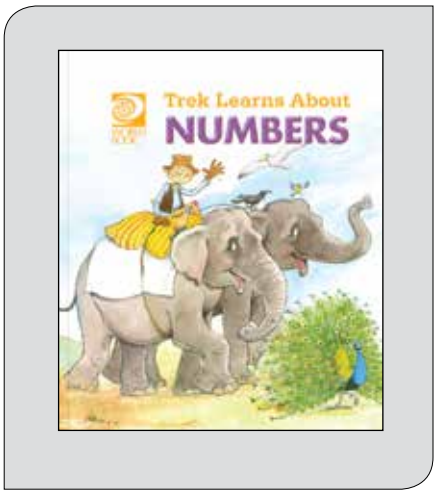

All about numbers

1.

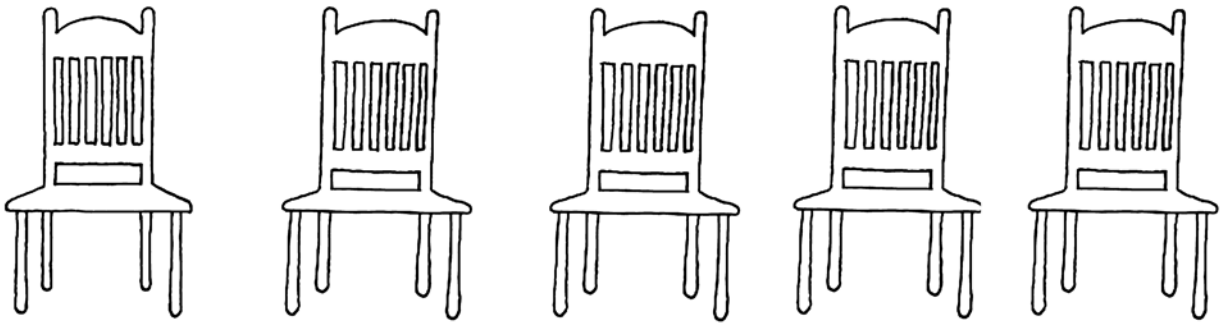

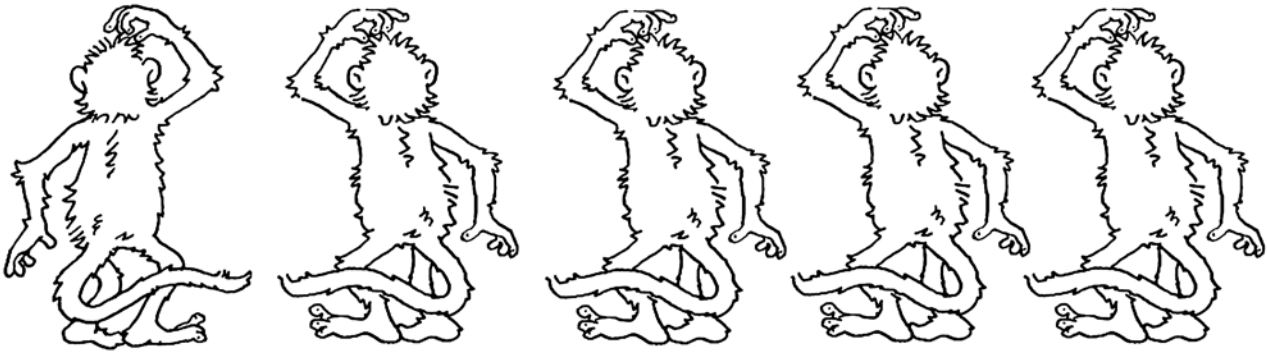

Are there enough chairs for each of the monkeys?

2. Draw a line from each monkey to a chair.

© 2014 World Book, Inc. All rights reserved. WORLD BOOK, WORLD BOOK EBOOKS, and the GLOBE DEVICE are registered trademarks of World Book, Inc. *Trek's Travels: Learns About Numbers*

3.

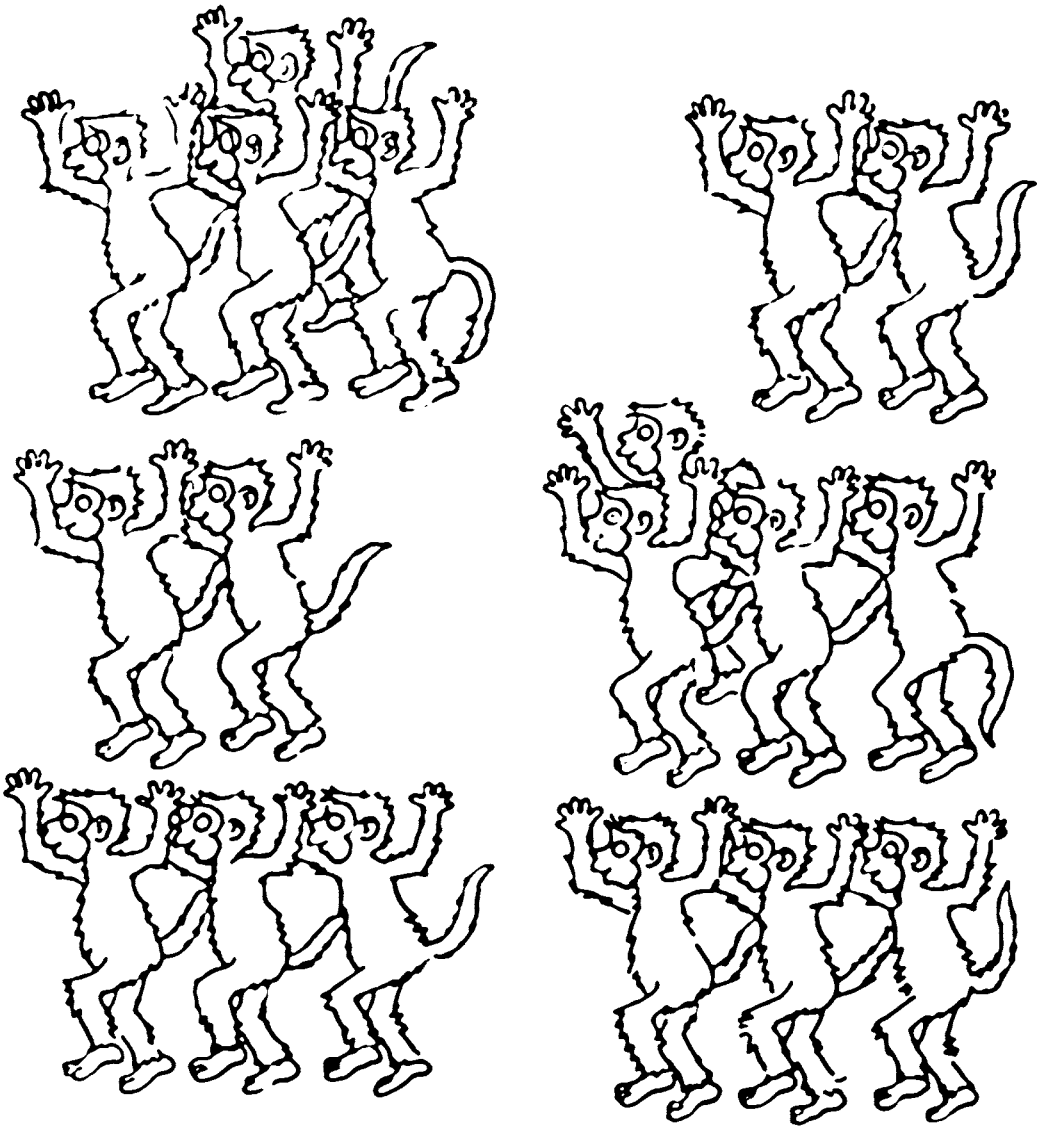

Draw a line to join the groups that have the same number of monkeys.

© 2014 World Book, Inc. All rights reserved. WORLD BOOK, WORLD BOOK EBOOKS, and the GLOBE DEVICE are registered trademarks of World Book, Inc. *Trek's Travels: Learns About Num*bers

4.

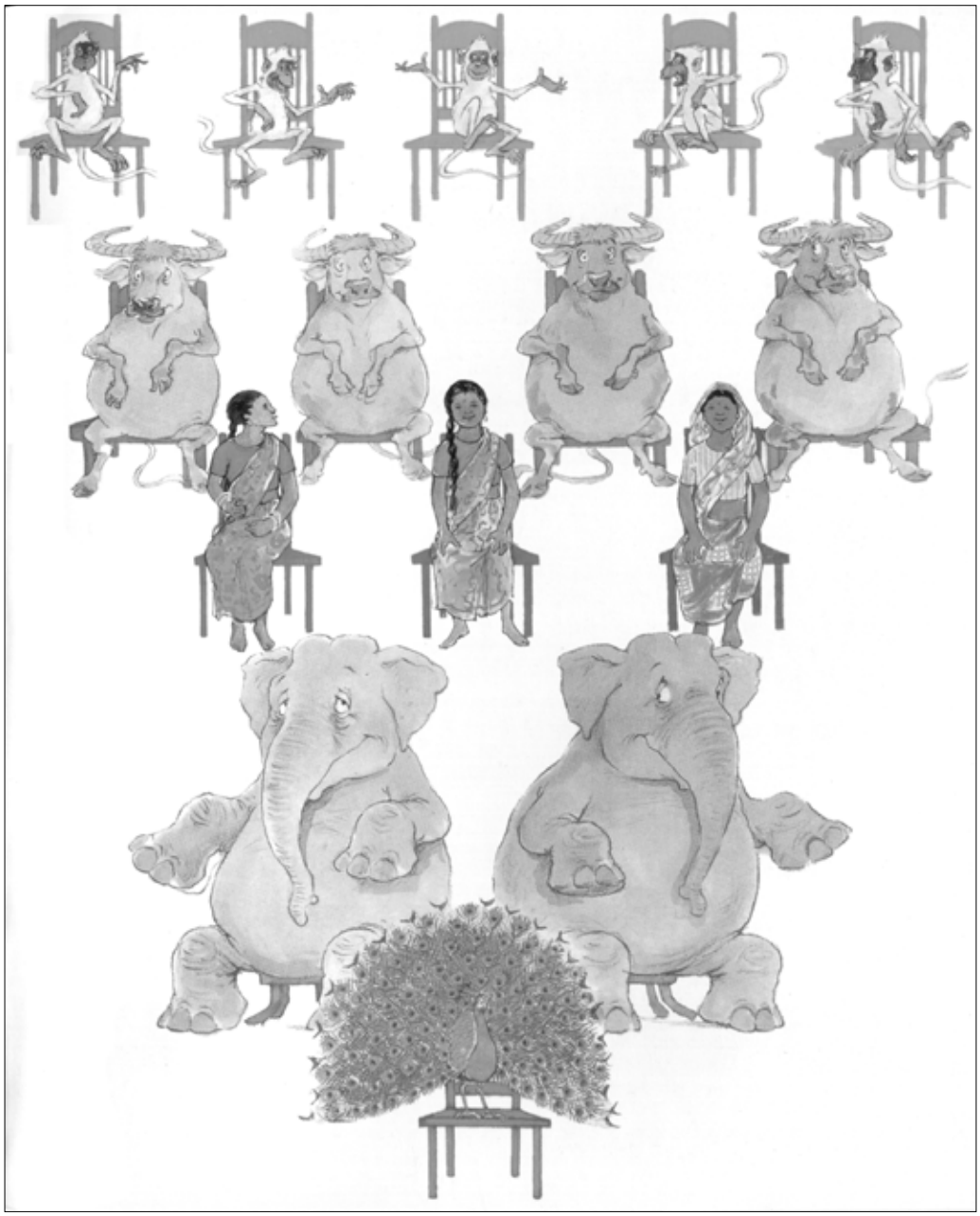

How many are there in each group?

_____

_____

_____

_____

_____

All about the animals

1. How many animals with two legs are there? _____

2. How many animals with four legs are there? _____

3. How many animals with tails can you see? _____

4. How many animals have trunks? _____

© 2014 World Book, Inc. All rights reserved. WORLD BOOK, WORLD BOOK EBOOKS, and the GLOBE DEVICE are registered trademarks of World Book, Inc. *Trek's Travels: Learns About Num*bers

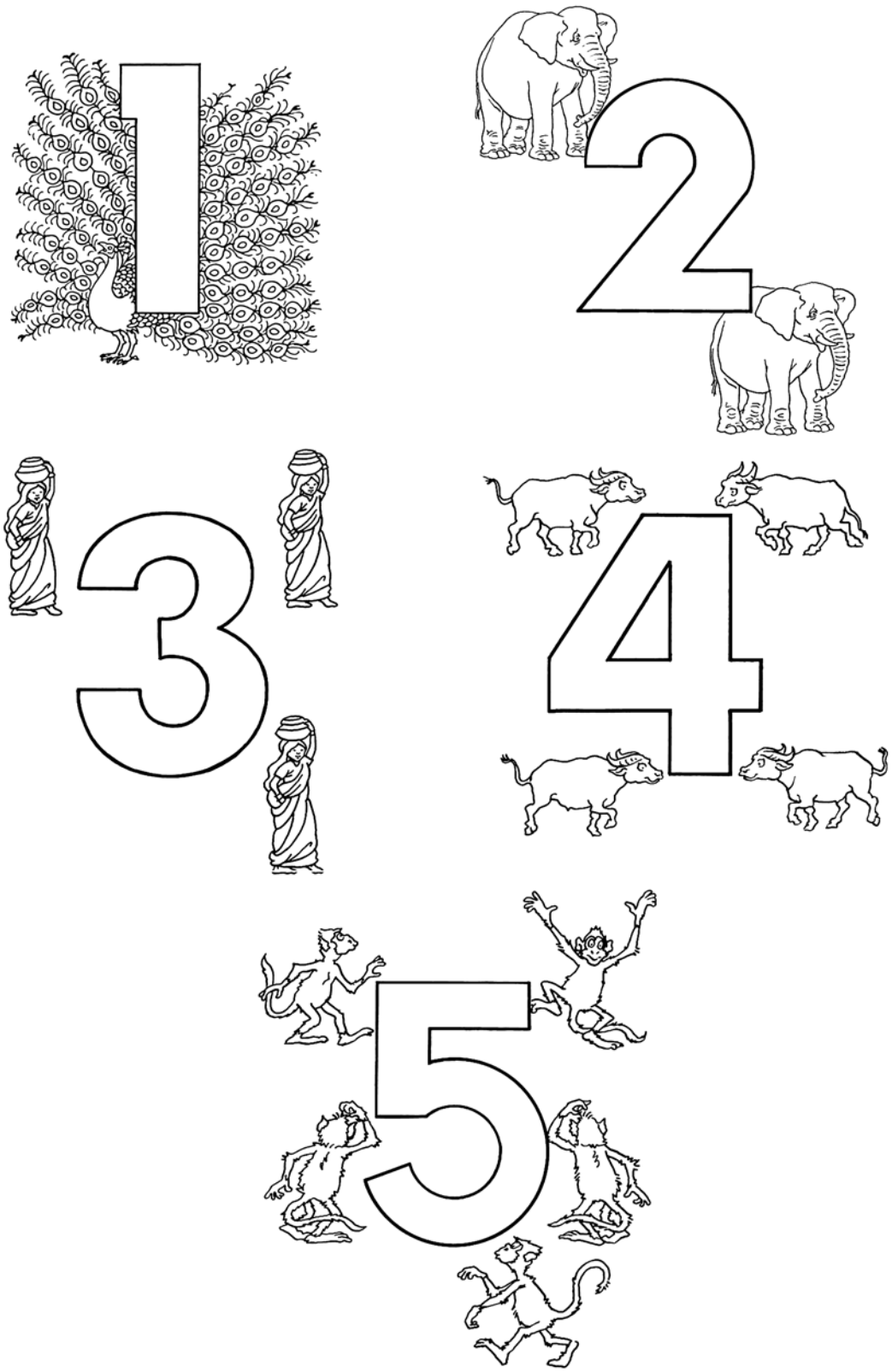

Count and color

© 2014 World Book, Inc. All rights reserved. WORLD BOOK, WORLD BOOK EBOOKS, and the GLOBE DEVICE are registered trademarks of World Book, Inc. *Trek's Travels: Learns About Num*bers

Trek's World Travels

Where in the world does Trek learn about numbers?

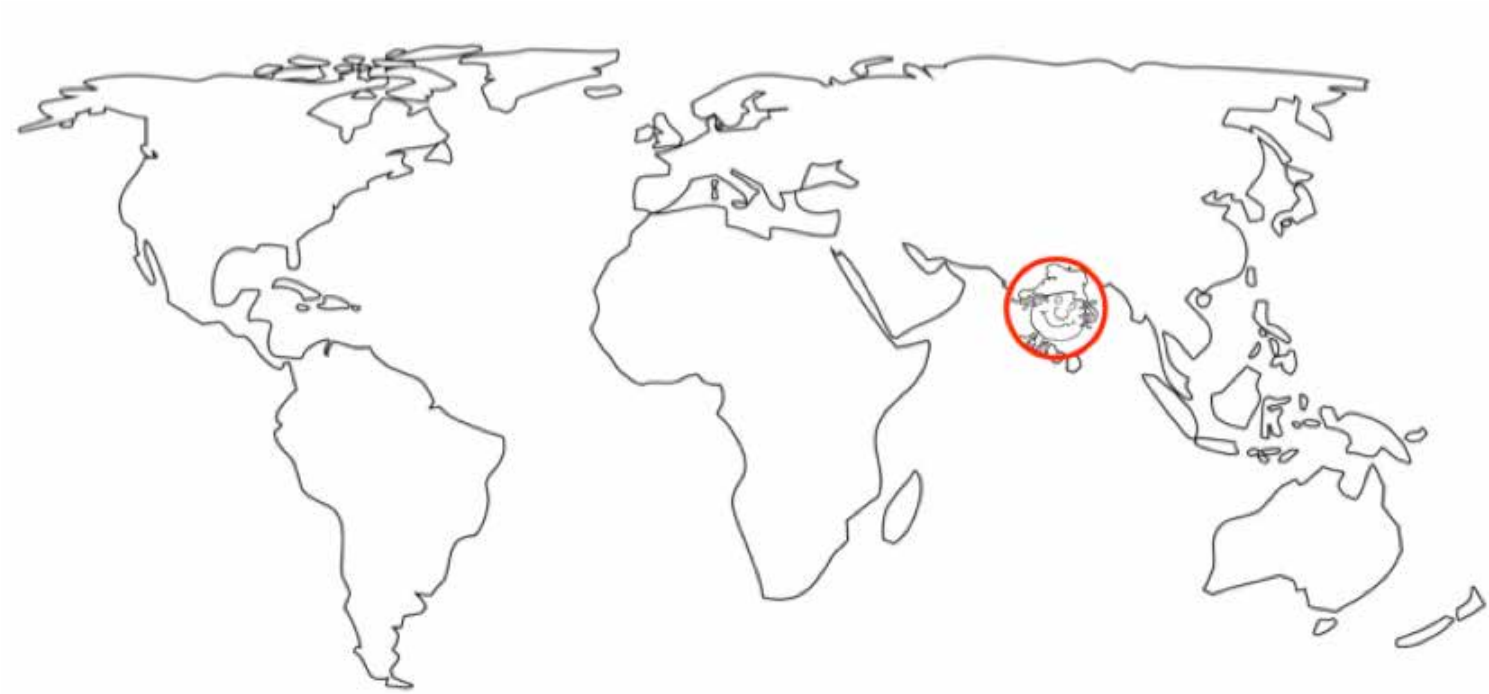

India

© 2014 World Book, Inc. All rights reserved. WORLD BOOK, WORLD BOOK EBOOKS, and the GLOBE DEVICE are registered trademarks of World Book, Inc. *Trek's Travels: Learns About Num*bers